Aboutpreschool.net

# Addition and Subtraction Worksheets

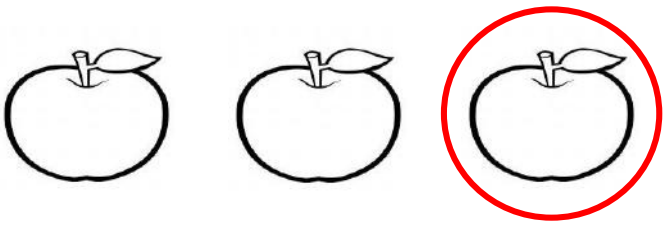

How many pictures do you see in each row if you remove the pictures that are circled?

3 - 1 =

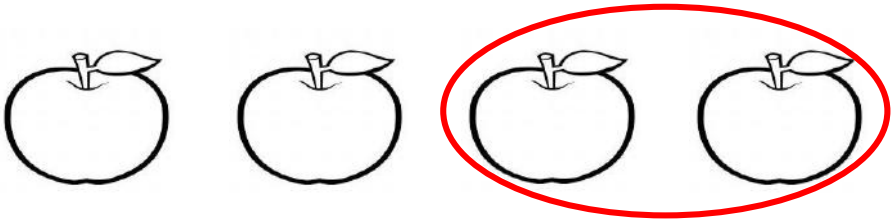

4 - 2 =

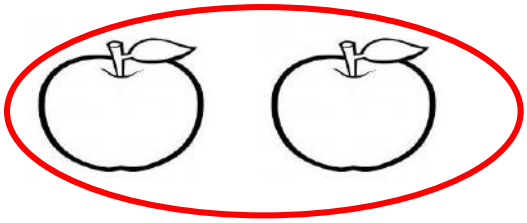

2 - 2 =

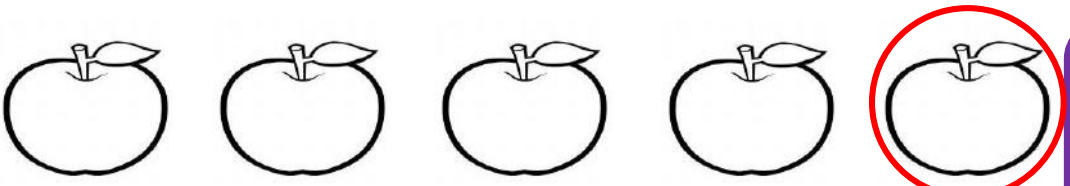

5 - 1 =