Aboutpreschool.net

Addition and Subtraction Worksheets

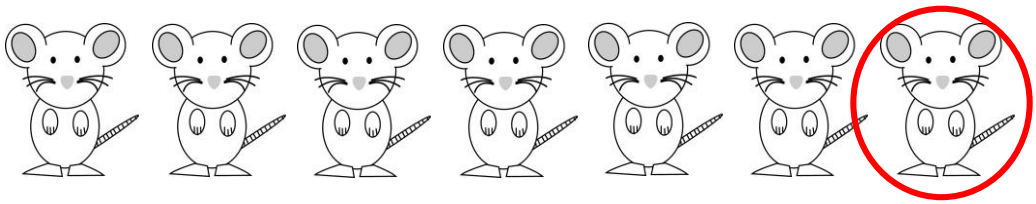

How many pictures do you see in each row if you remove the pictures that are circled?

7 - 1 =

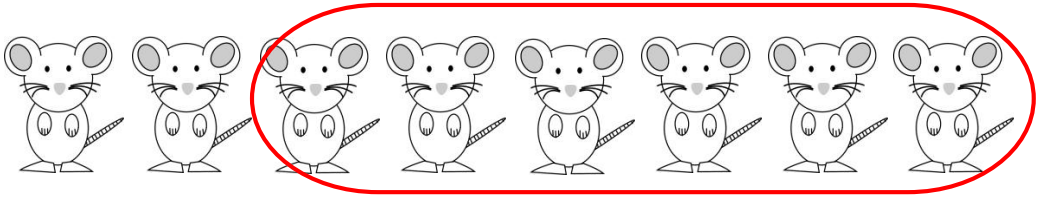

8 - 6 =

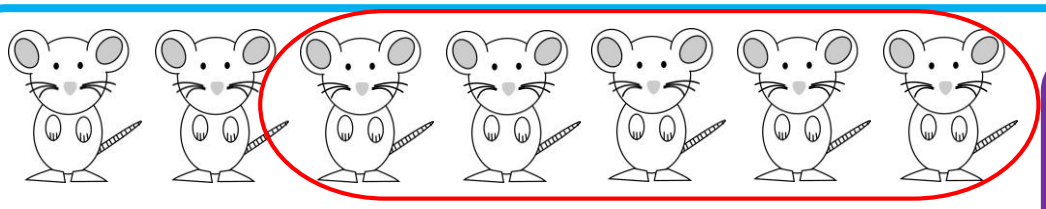

7 - 5 =

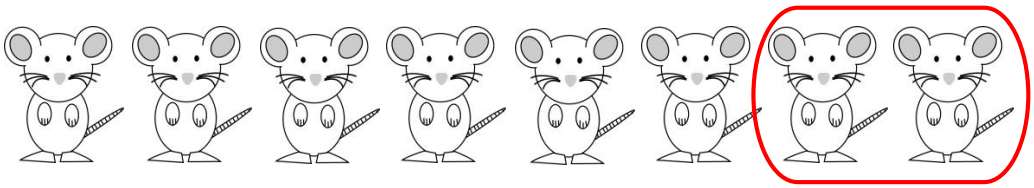

8 - 2 =