Basic Subtraction Worksheets

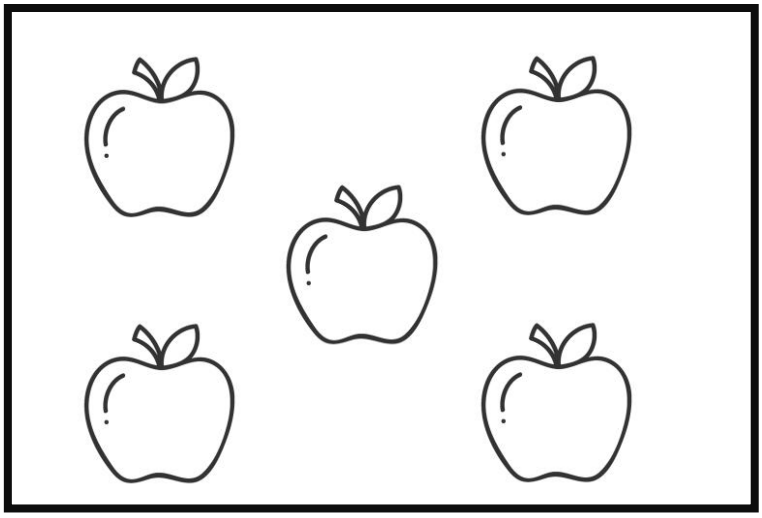

Fill out the box the right answer.

5 - 3 = ☐

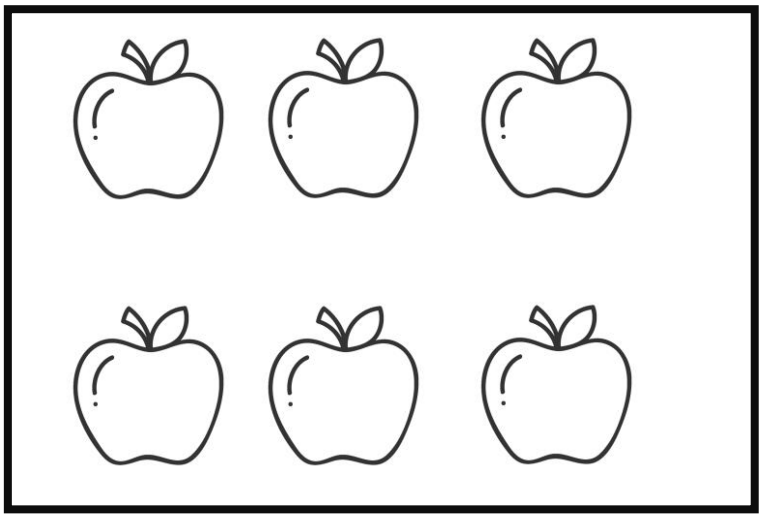

6 - 4 = ☐

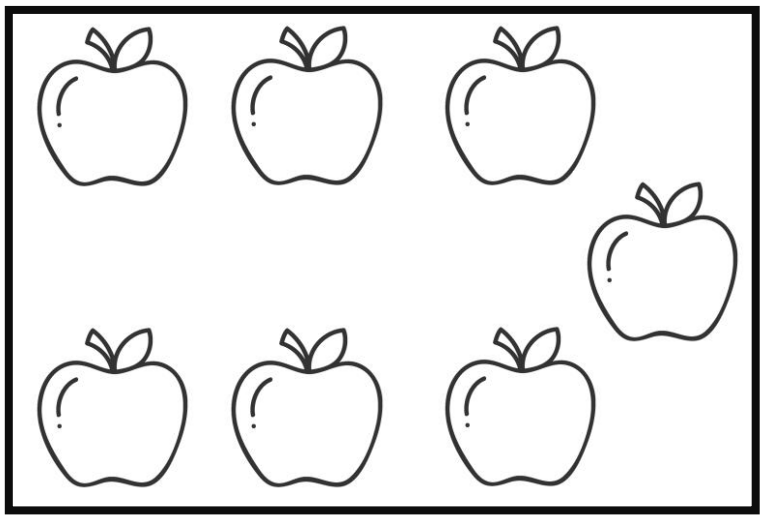

7 - 1 = ☐