About Preschool

aboutpreschool.net

Find Numbers

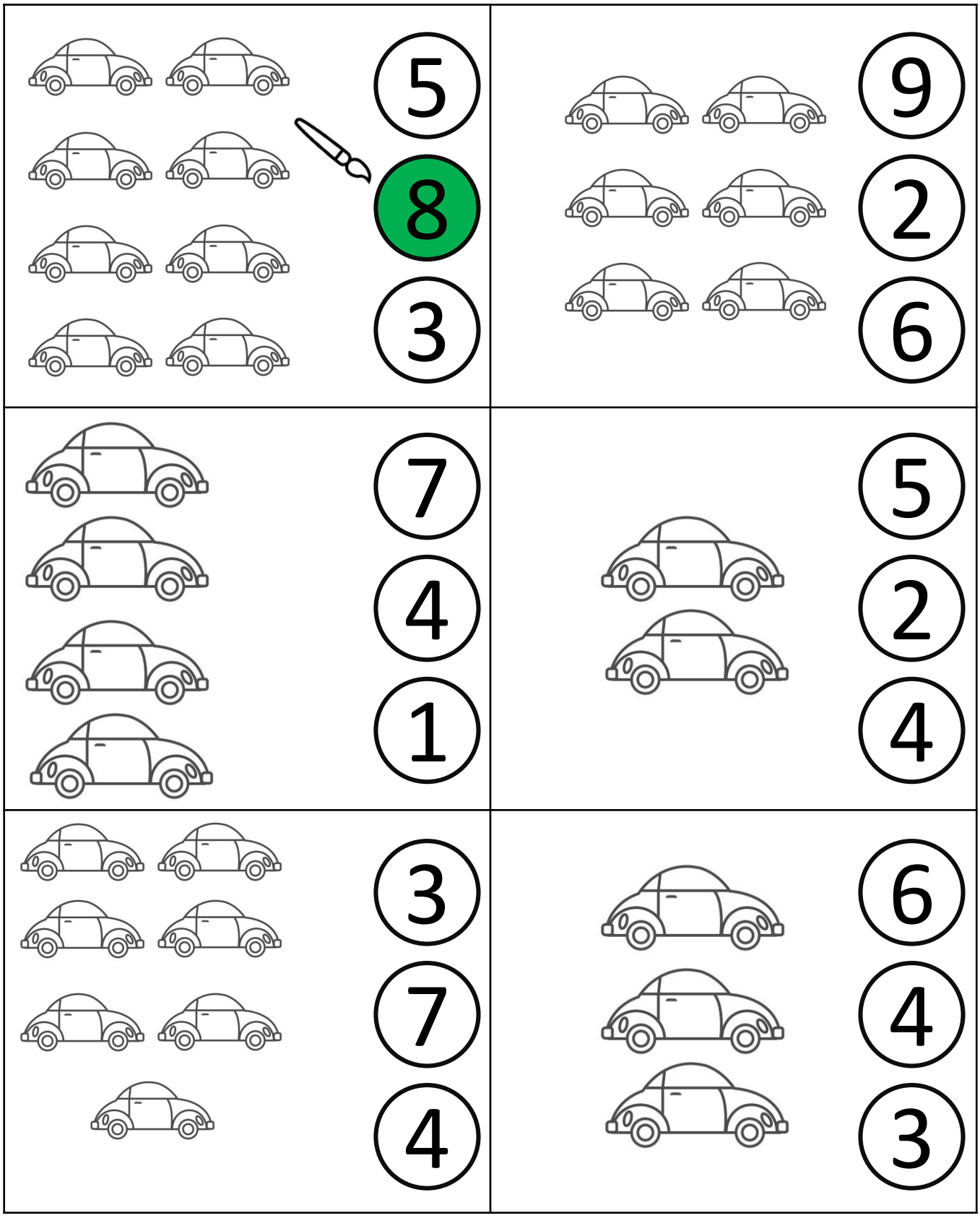

How many are there ?