Student Name: _____ Teacher: _____

Class: _____ Date: _____

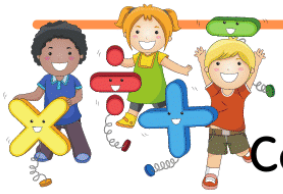

Addition Worksheet

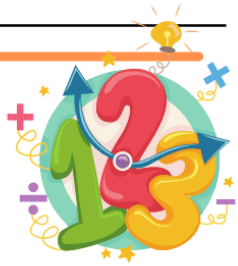

Collect the items in the picture and find the result and circle the appropriate number.

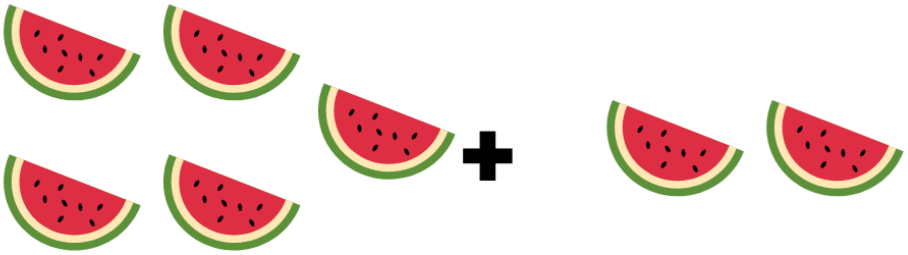

9 7

5 8

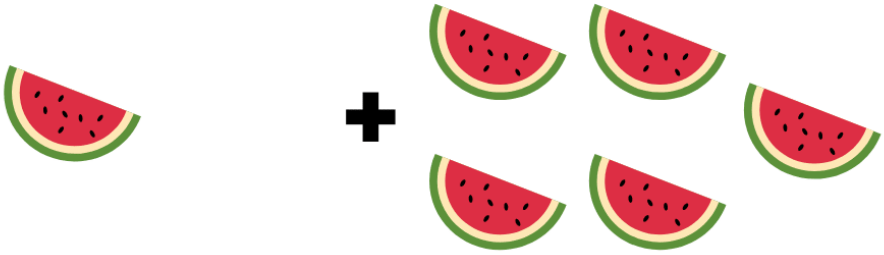

1 7

2 6

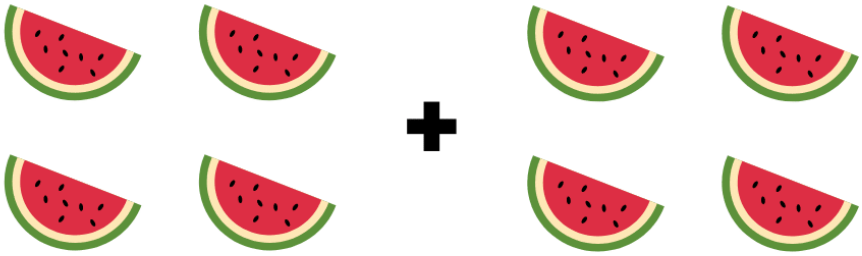

3 5

8 6

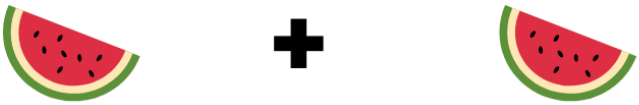

3 4

2 1