Student Name: _____ Teacher: _____

Class: _____ Date: _____

Numbers Worksheet

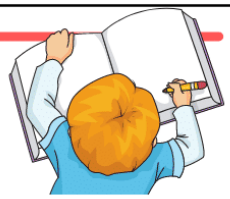

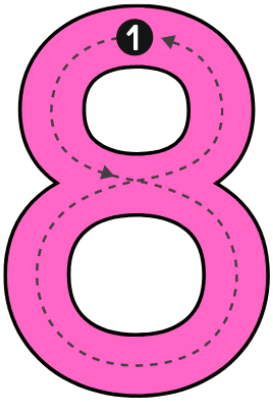

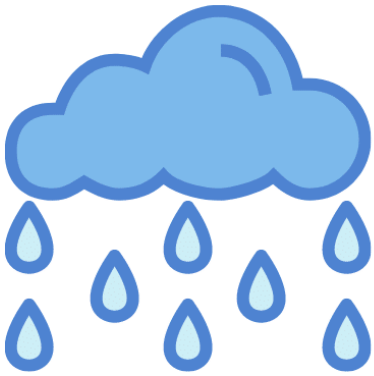

How many raindrops are there?

8 8 8 8 8 8 8 8

8 8 8 8 8 8 8 8

Draw 8 apple on the tree.

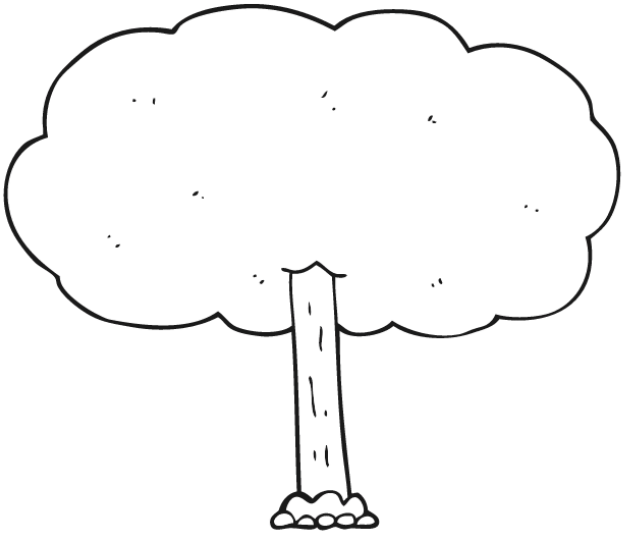

Draw 8 balloon on the child's hand.

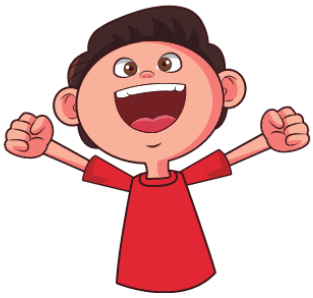