Student Name: _____ Teacher: _____

Class: _____ Date: _____

Subtraction Worksheet

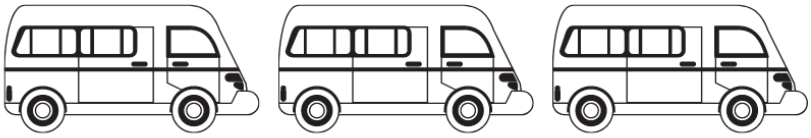

Solve the subtraction by crossing out the numbers to be subtracted.
Write the answers in the box.

3 – 3 = ☐

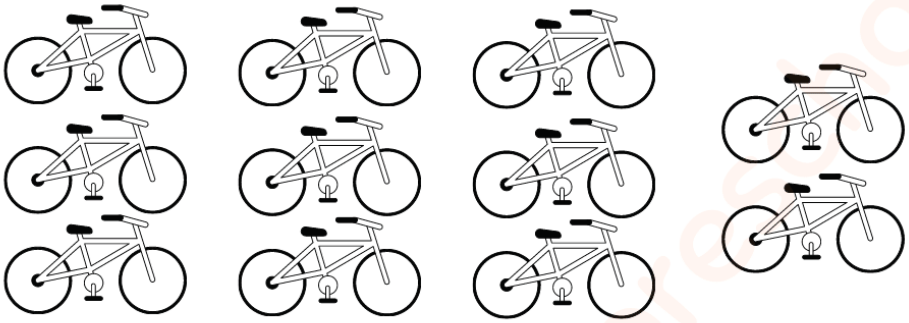

11 – 6 = ☐

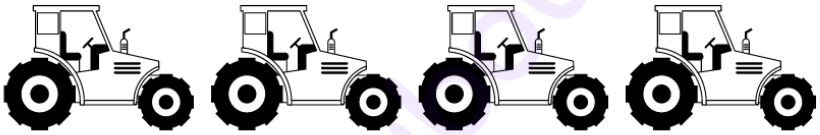

4 – 4 = ☐

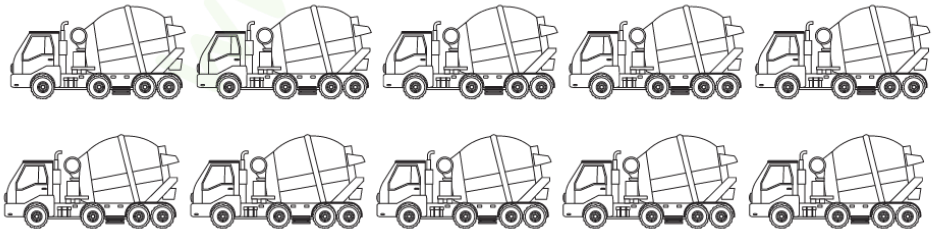

10 – 9 = ☐

www.aboutpreschool.net