Student Name: _____ Teacher: _____

Class: _____ Date: _____

Subtraction Worksheet

Solve the subtraction by crossing out the numbers to be subtracted.
Write the answers in the box.

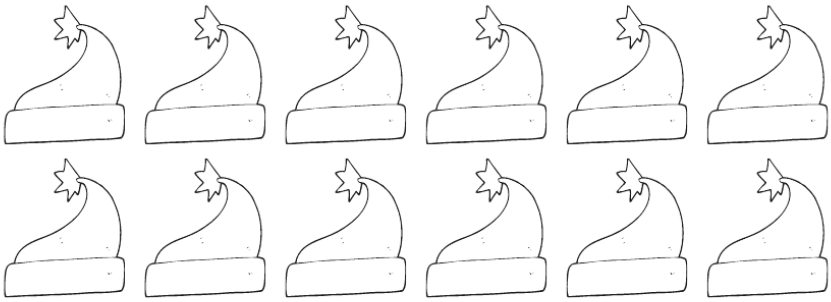

12 – 7 = ☐

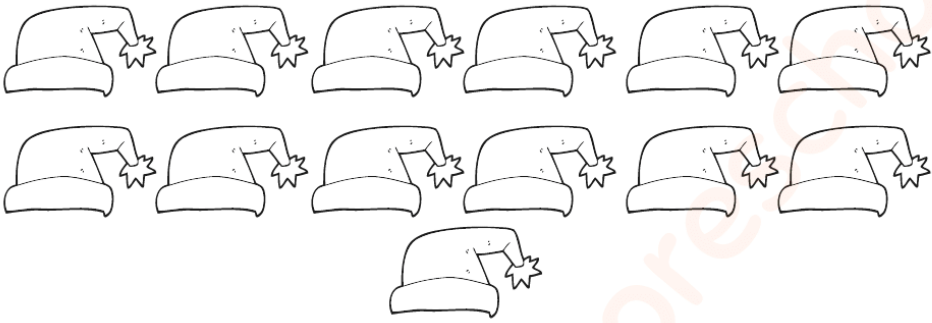

13 – 3 = ☐

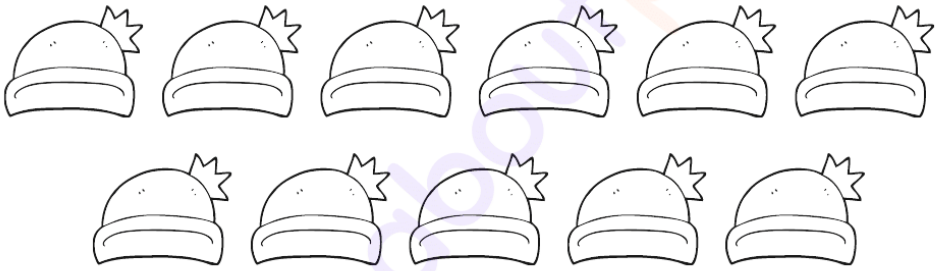

11 – 1 = ☐

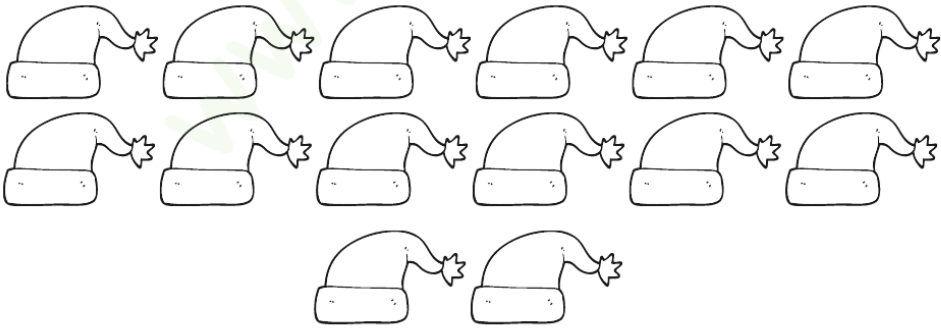

14 – 2 = ☐

www.aboutpreschool.net