Student Name: _____ Teacher: _____

Class: _____ Date: _____

Subtraction Worksheet

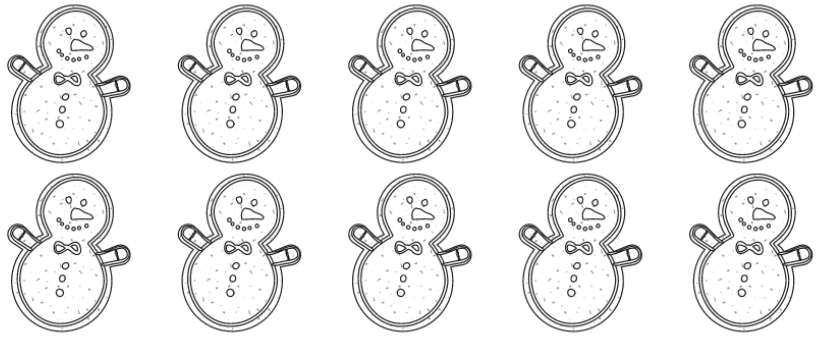

Solve the subtraction by crossing out the numbers to be subtracted.
Write the answers in the box.

10 – 8 = ☐

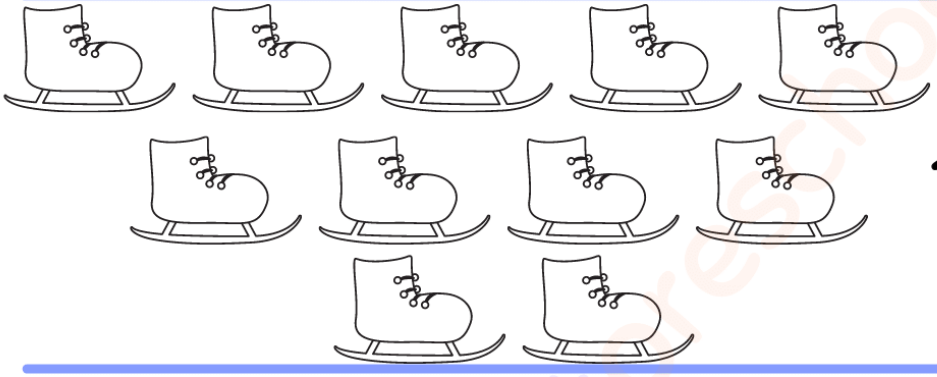

11 – 10 = ☐

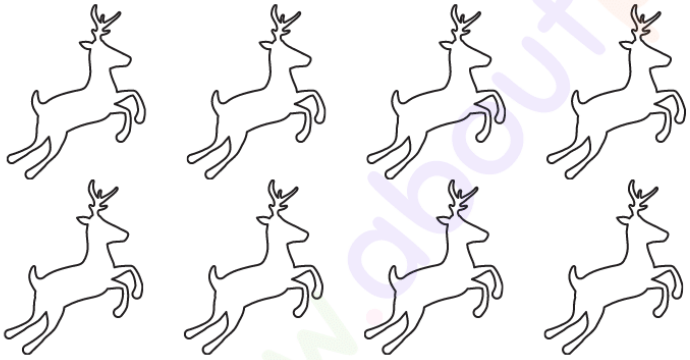

8 – 8 = ☐

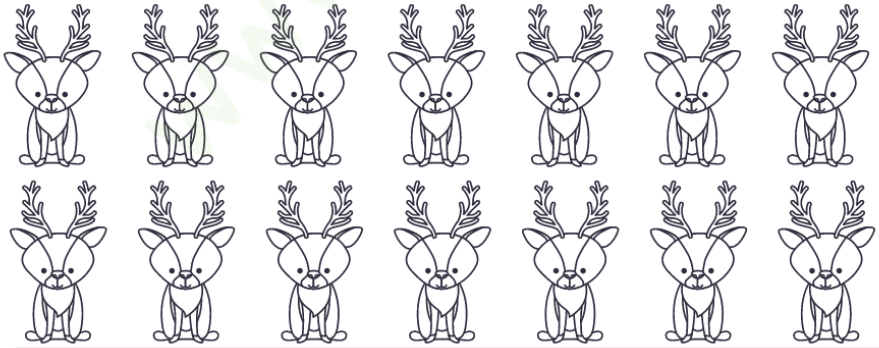

14 – 11 = ☐

www.aboutpreschool.net