Student Name: _____ Teacher: _____

Class: _____ Date: _____

Number

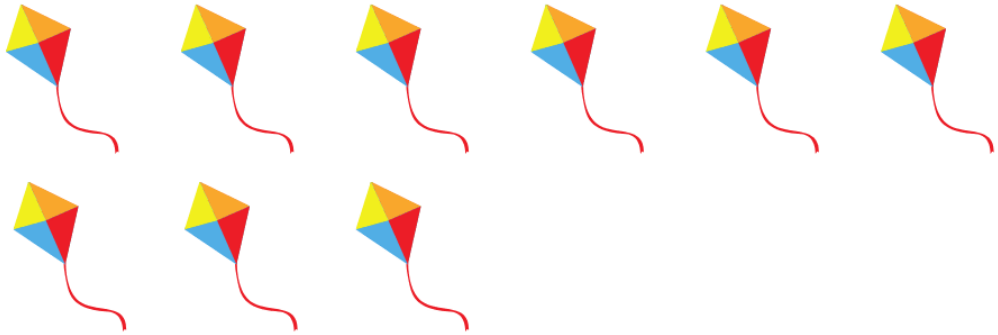

Count the number of objects in each row. Circle(O) the number in the box

10 9

8 7

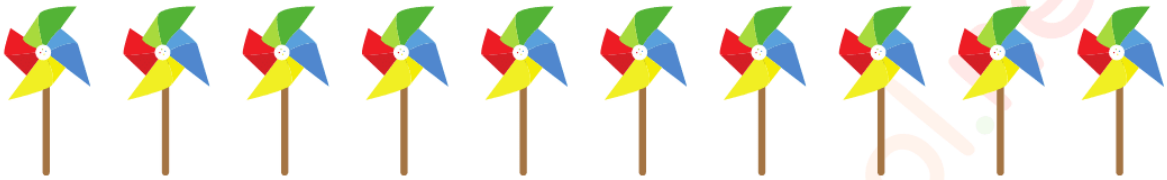

10 9

11 8

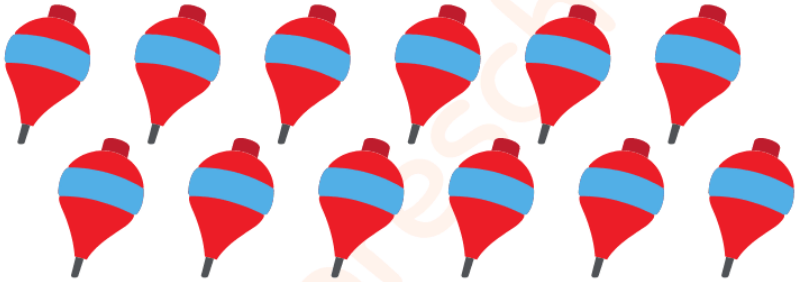

11 14

12 10

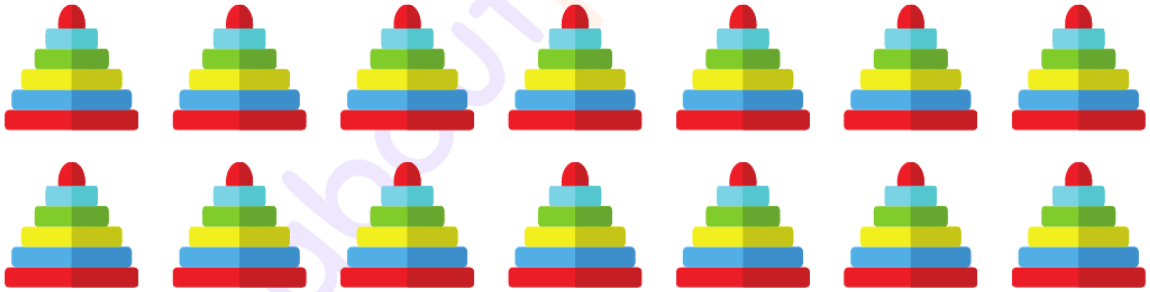

12 13

15 14

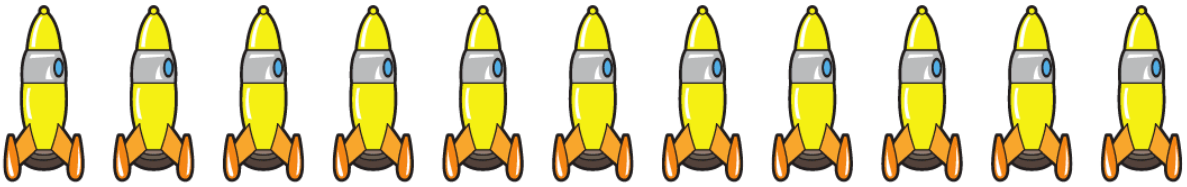

11 10

12 15

aboutpreschool.net