Student Name: _____ Teacher: _____

Class: _____ Date: _____

Number

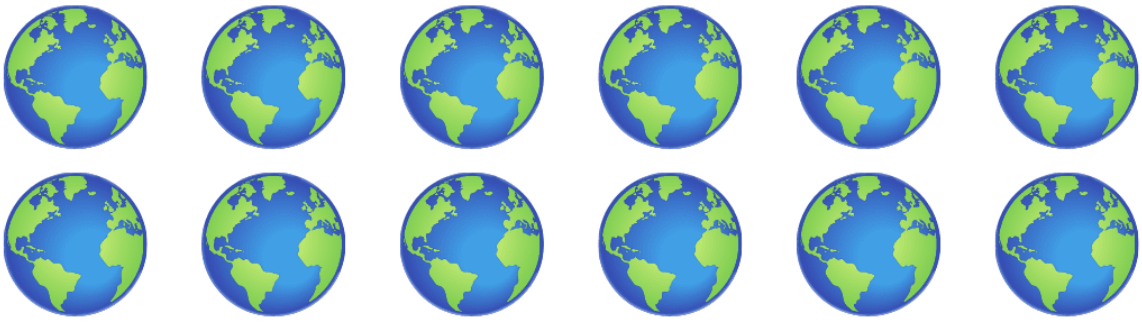

Count the number of objects in each row. Circle(O) the number in the box

12 19

11 17

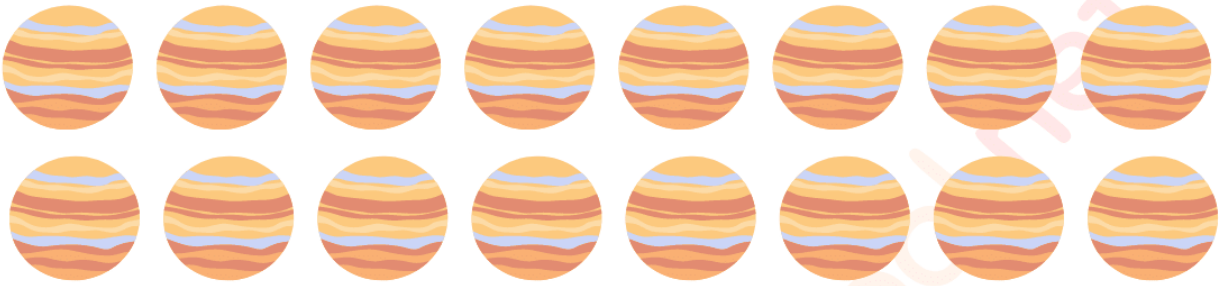

10 16

11 18

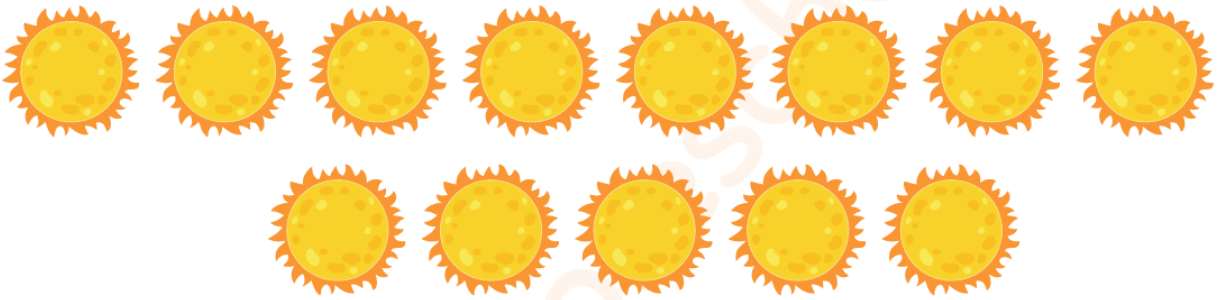

15 14

18 13

15 14

13 11

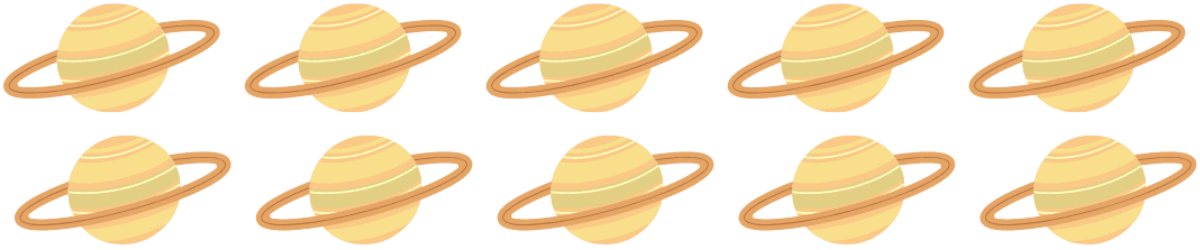

19 10

12 11

facebook.com/Aboutpreschool.net www.aboutpreschool.net